Maths Challenge

Mon 17th April – Fri 28th April

The Perplexing Pentagons

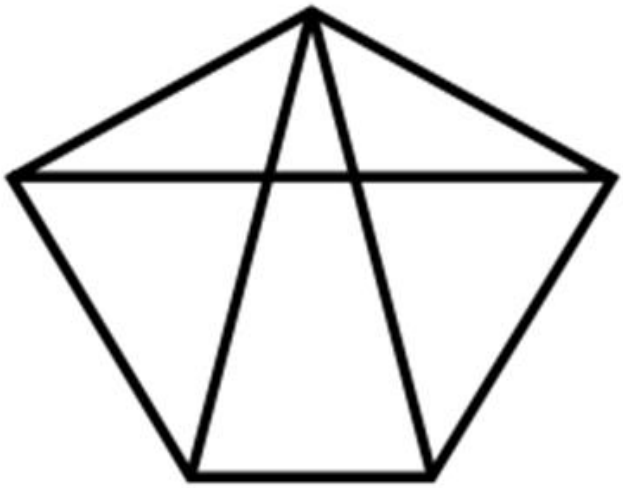

How many triangles are there in this partially-connected pentagon?

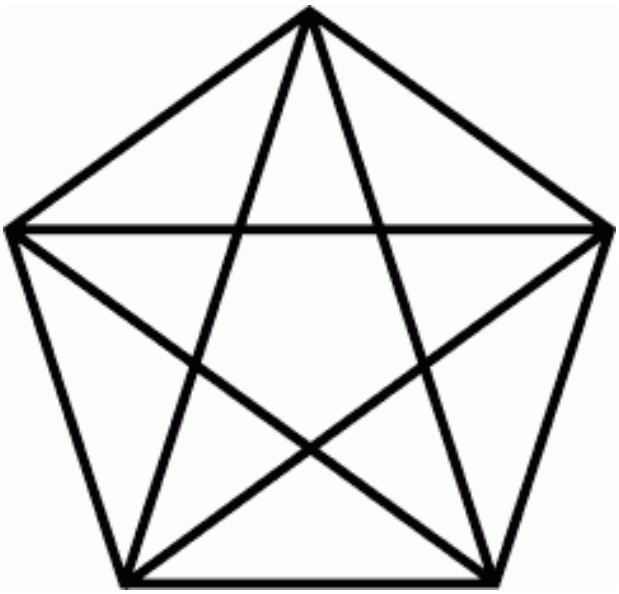

Even more interesting: How many triangles are there in this fully-connected pentagon?

Solution to Shape Shambles

The shapes stand for:

▲ ≡ 8 ● ≡ 5 ♣ ≡ 6

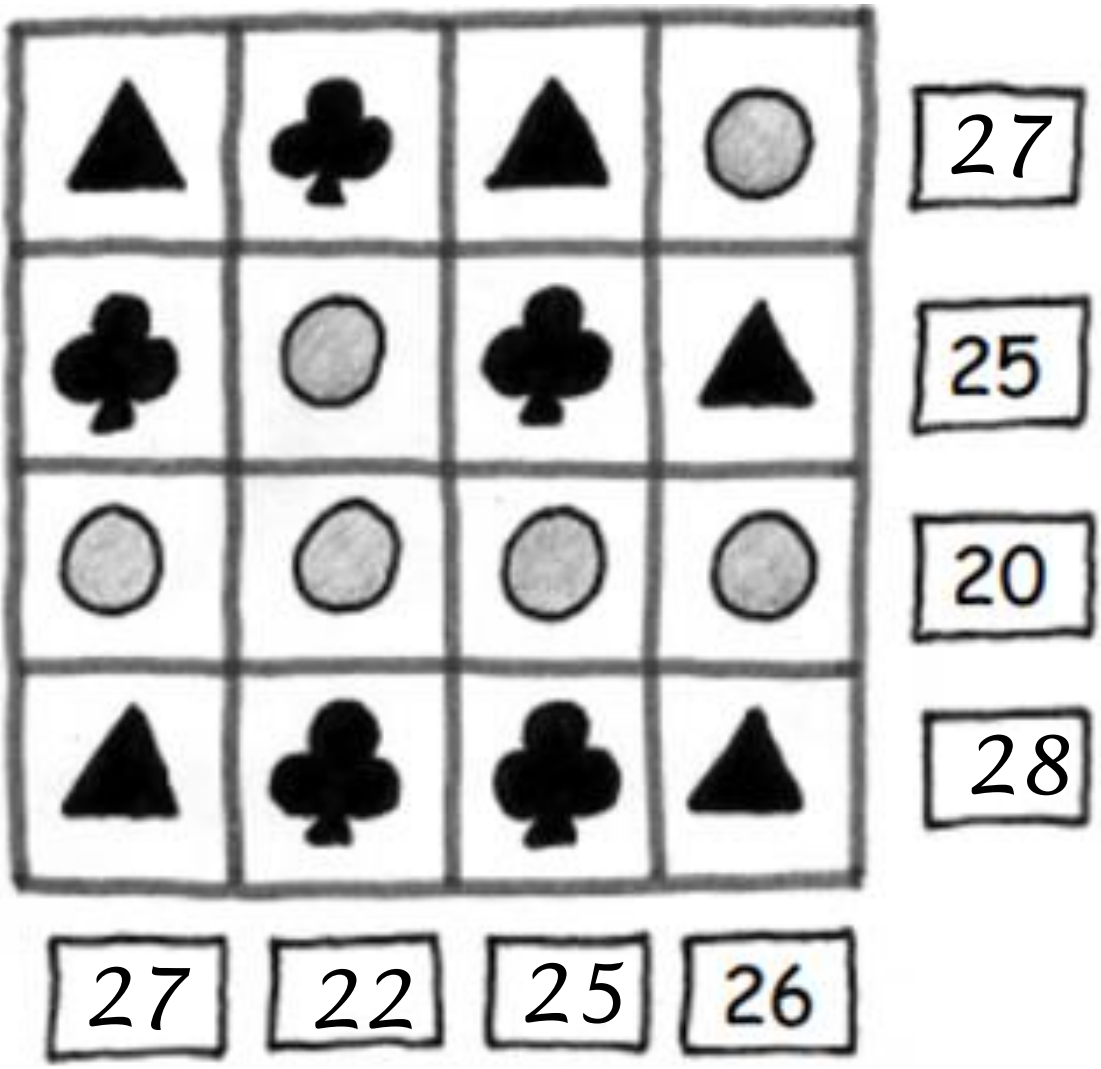

Giving totals of:

I accepted answers which gave either the totals or the values for each symbol!